4x4 FUTOSHIKI PUZZLES

NO STARTING HINTS

Fill in the grid so that each row and column contains the numbers 1-4 exactly one time each. The inequality symbols between cells must be obeyed.

EASY PUZZLE 1

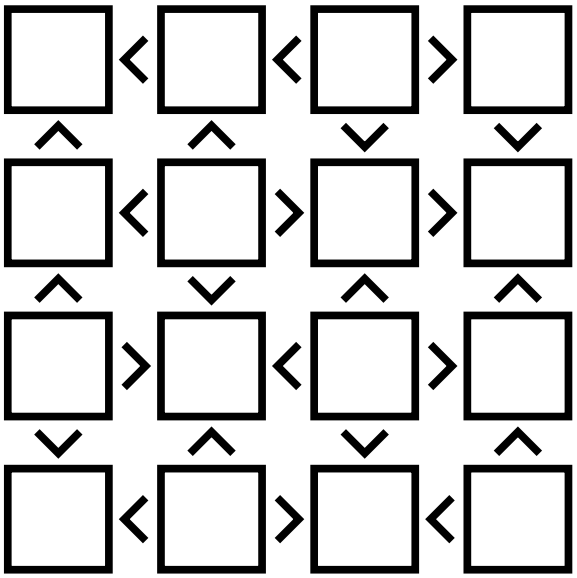

EASY PUZZLE 2

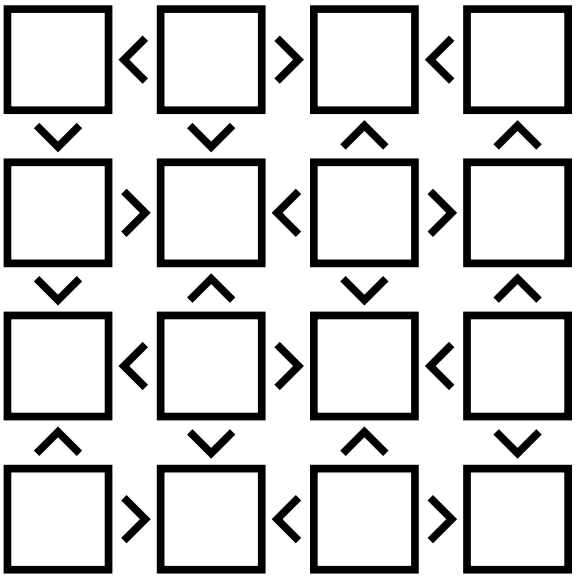

EASY PUZZLE 3

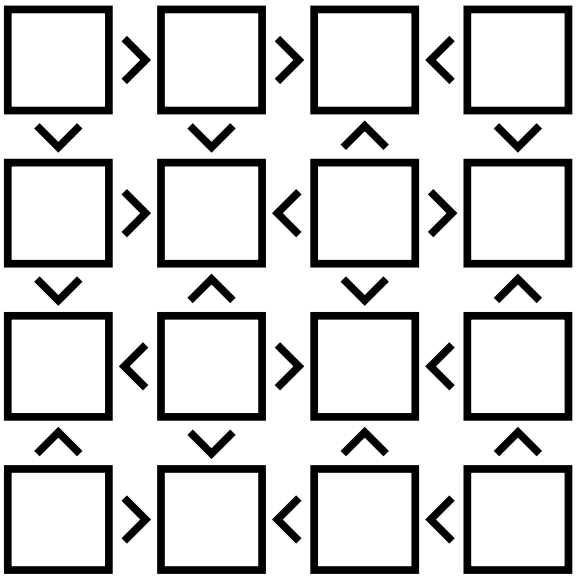

EASY PUZZLE 4

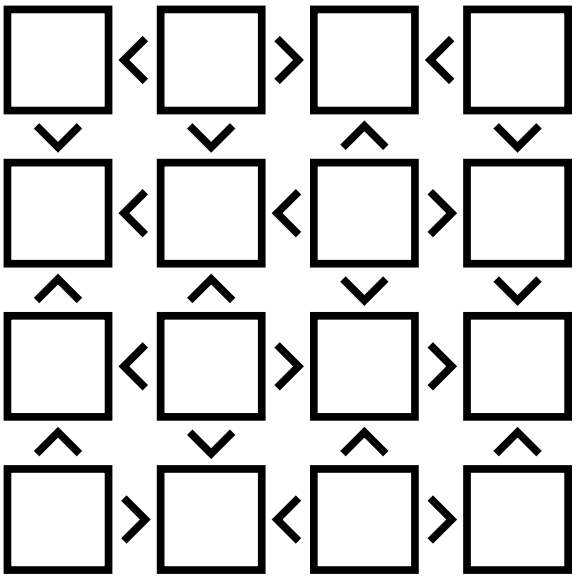

4x4 FUTOSHIKI PUZZLES

NO STARTING HINTS

Fill in the grid so that each row and column contains the numbers 1-4 exactly one time each. The inequality symbols between cells must be obeyed.

MEDIUM PUZZLE 1

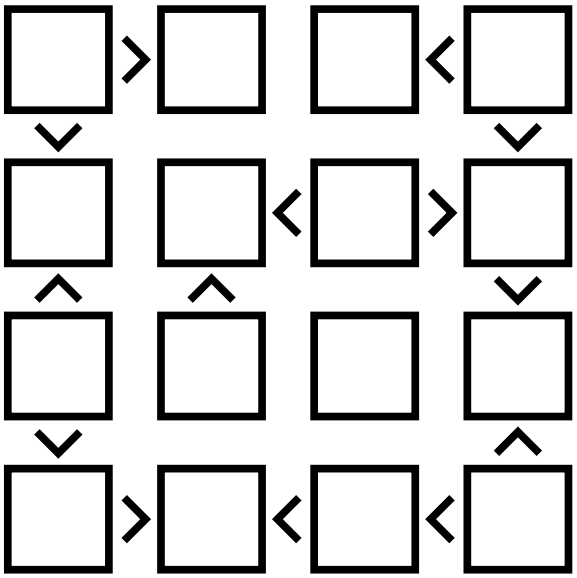

MEDIUM PUZZLE 2

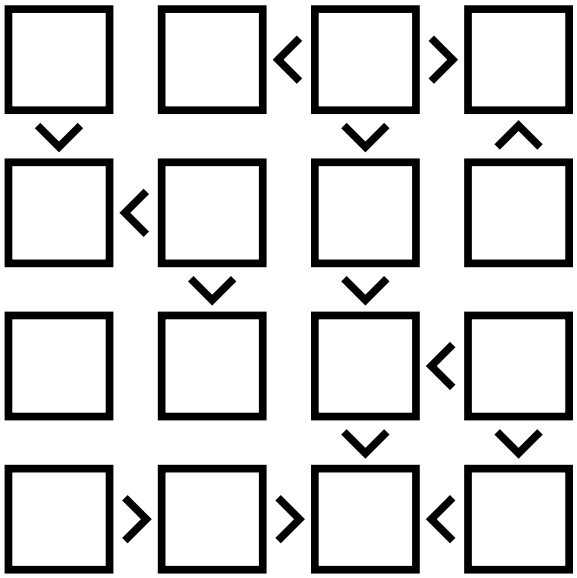

MEDIUM PUZZLE 3

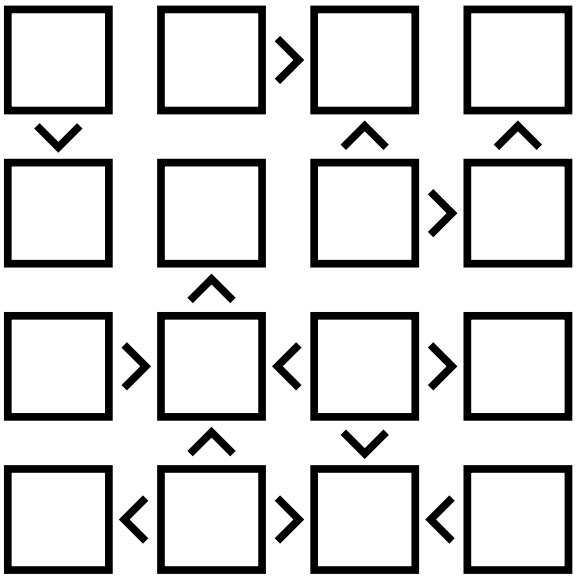

MEDIUM PUZZLE 4

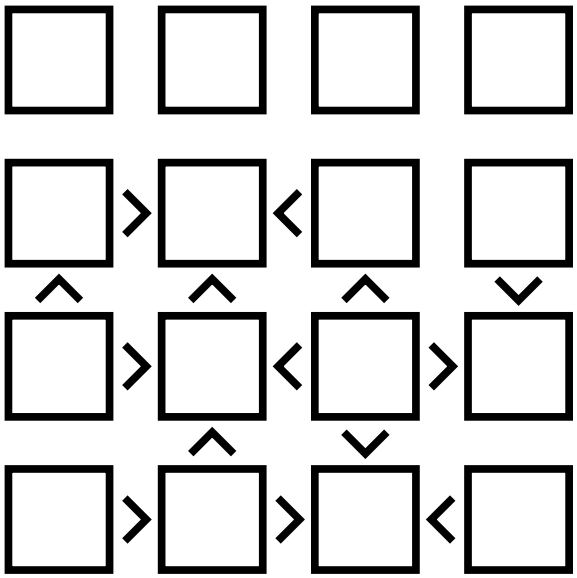

4x4 FUTOSHIKI PUZZLES

NO STARTING HINTS

Fill in the grid so that each row and column contains the numbers 1-4 exactly one time each. The inequality symbols between cells must be obeyed.

HARD PUZZLE 1

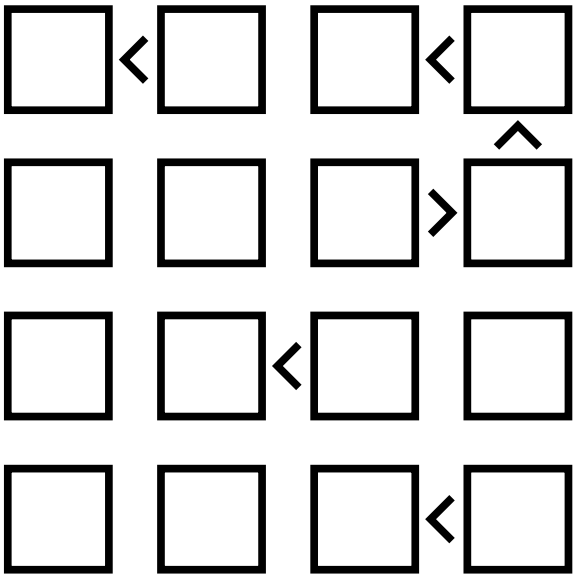

HARD PUZZLE 2

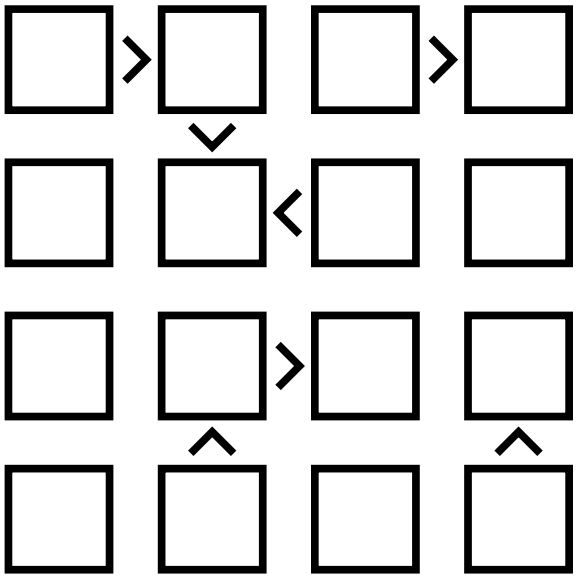

HARD PUZZLE 3

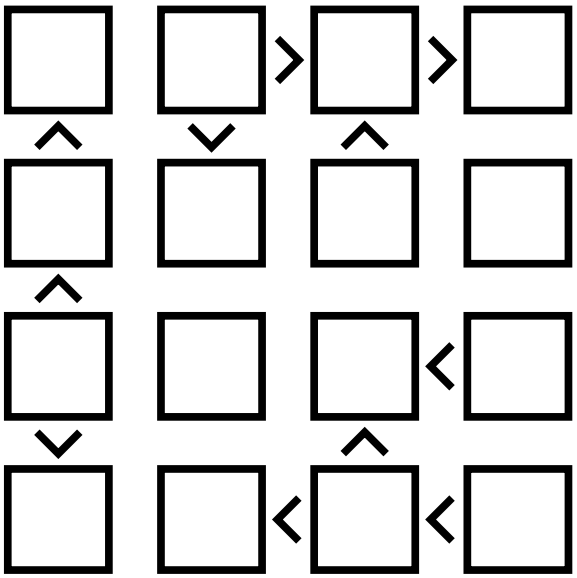

HARD PUZZLE 4

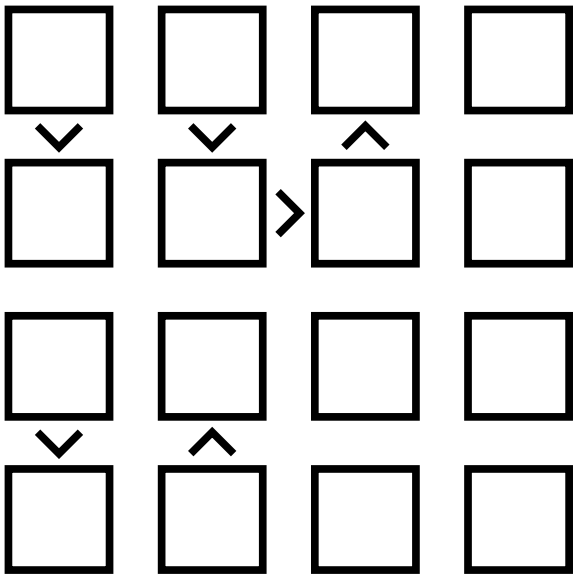