Trini's car breaks down on a highway. Trini estimates that she is 20 to 30 miles from the nearest car repair shop. She calls a towing company that charges a fee of $80 plus $3 per mile to tow a car.

| |
|---|
| Let Statement: |
| Inequality to Solve: |
| Solution Method: |
| Algebraic Solution: |
| Graphical Solution: |
| Written Solution: |

Six less than two times a number is less than 10 or five times the number minus five is greater than 25. What values could the number be?

| |
|---|
| Let Statement: |
| Inequality to Solve: |
| Solution Method: |
| Algebraic Solution: |
| Graphical Solution: |
| Written Solution: |

Jerry is planning a party and wants to have a DJ with giveaways. He has found a DJ that will charge him $500 for the music and provide giveaways for $1.50 per person. If his goal is to keep the average cost per person between $3.50 and $4.00, how many people should he invite to the party?

| |
|---|
| Let Statement: |
| Inequality to Solve: |
| Solution Method: |
| Algebraic Solution: |
| Graphical Solution: |
| Written Solution: |

Five less than the product of -2 and a number is less than -15 or the sum of 3 times a number and 2 is less than -4. What values could the number be?

| |
|---|
| Let Statement: |
| Inequality to Solve: |
| Solution Method: |
| Algebraic Solution: |
| Graphical Solution: |
| Written Solution: |