Remove This Flap

From a Graph

From an Equation

From a Table

Finding Intercepts

X-Intercept: Identify the point where the graph crosses the x-axis.

Y-Intercept: Identify the point where the graph crosses the y-axis.

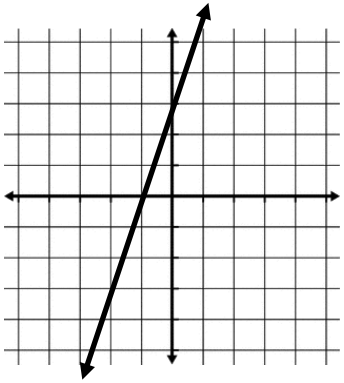

$y = -x + 2$

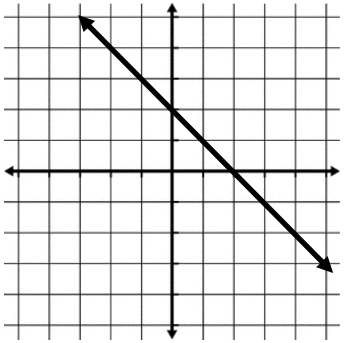

$5x - 2y = 30$

X-Intercept: Plug in 0 for y. Solve for x.

Y-Intercept: Plug in 0 for x. Solve for y.

X-Intercept: Find the value in the table where y is 0.

Y-Intercept: Find the value in the table where x is 0.

x	y
-3	0
3	1
6	2
9	3

x	y
12	-6
8	-3
4	0
0	3